4-H Sheep

Jasper County
Derived from Pulaski
County Record Sheet A
Grade 8

Name_____ 4-H Club _____

Leader Signature: _____

1. Find the genotype and phenotype of the following: Ram is an RR and the Ewe is an Rr.

2.

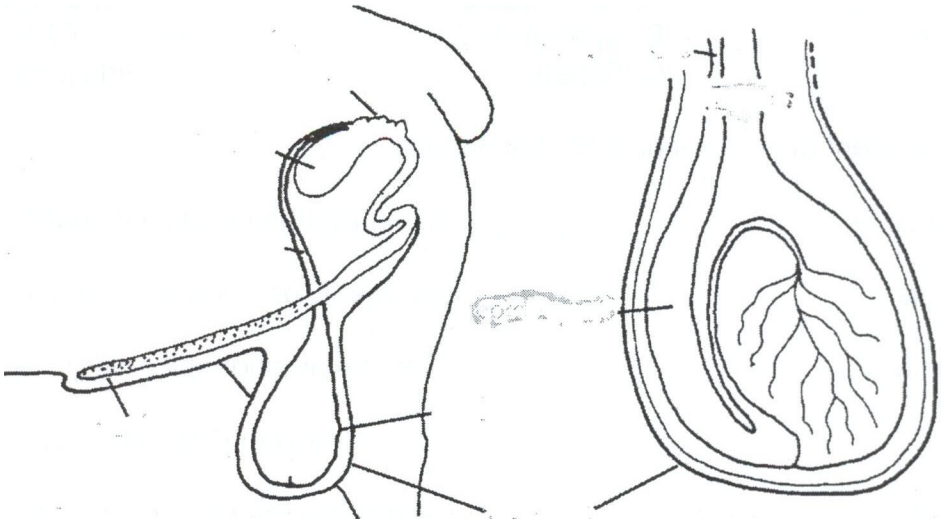

Identify the male parts of the reproductive system:

3. Creep feeds need to have _____ to _____ percent protein, while lambs that reach 50-60 pounds require _____ to _____ protein levels.

4. All sheep should have plenty of clean fresh _____ in front of them at all times.

5. Make a list of items that you will need to bring with you to the fair for your sheep project:

_____ _____

_____ _____

_____ _____

_____ _____

6.

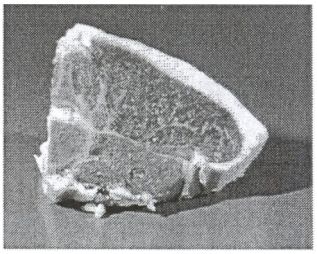

Identify the following cuts of lamb:

A. Arm Chop
B. Loin Chop
C. Sirloin Steak

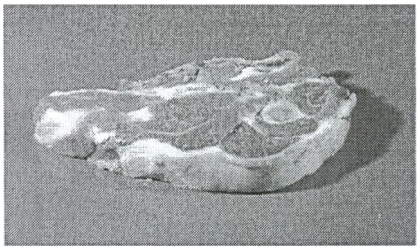

A. Arm Chop
B. Loin Chop
C. Sirloin Steak

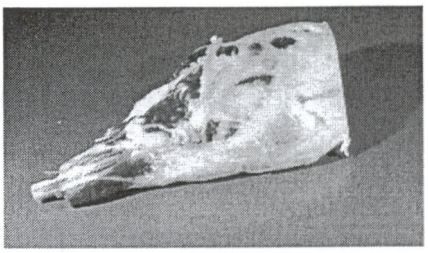

A. Shoulder Roast
B. Loin Roast
C. Whole Leg

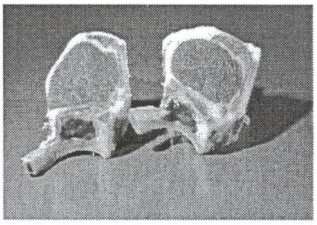

A. French Rib Chop
B. Sirloin Steak
C. Arm Chop

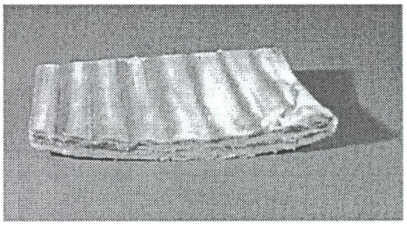

A. Rack Roast
B. Spareribs
C. Riblets

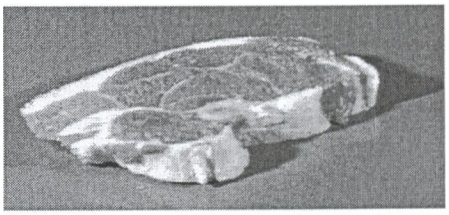

A. French Rib Chop
B. Loin Chop
C. Sirloin Steak

7. Match the treatment or prevention with the disease:

A. Enterotoxemia	____ Eliminate the conditions that cause it
B. Coccidiosis	____ Vitamin E or selenium injections
C. Pneumonia	____ Optimal nutrition, clean dry fleece
D. Navel ill	____ Vaccinate with Clostridium type D
E. Sore Mouth	____ Good balance of calcium to phosphorus
F. Stiff Lamb	____ Drugs and feed additives help control
G. Urinary Calculi	____ Vaccinate the flock
H. Club lamb fungus	____ apply iodine and clean lambing areas

8. Meat from sheep older than 12 months is referred to as _____.

Answers to all the questions can be found in the “Sheep Resource Handbook” 4-H 194R